Name :

Date :

Let's Measure!

Colour and count the correct number of blocks to show how tall the object is.

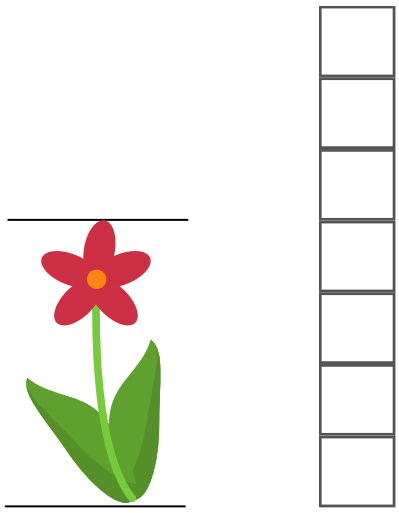

The flower is _____ blocks tall.

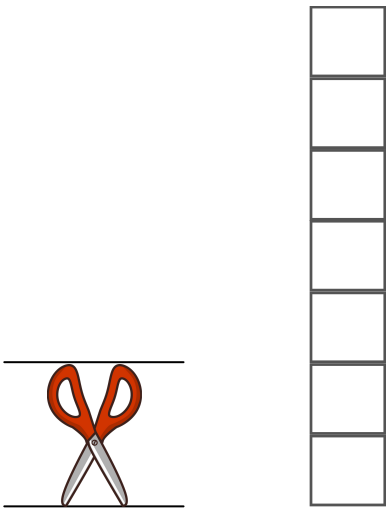

The scissor is _____ blocks tall.

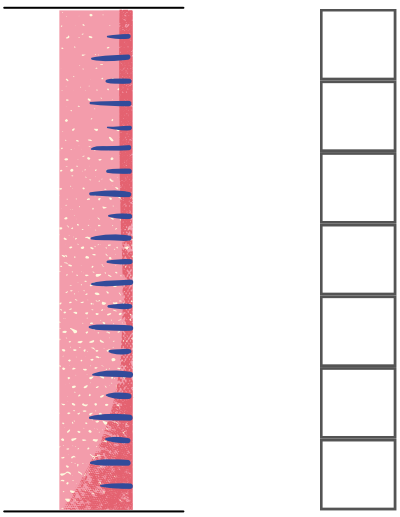

The ruler is _____ blocks tall.

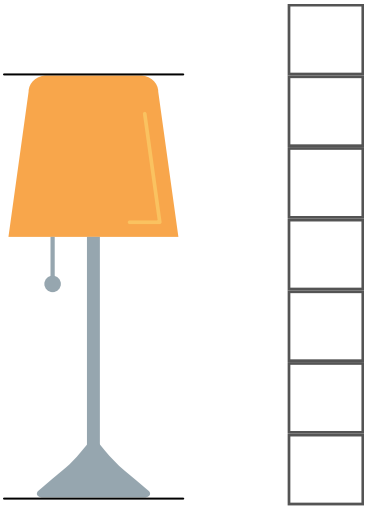

The lamp is _____ blocks tall.