Name :

Date :

Which is the longest?

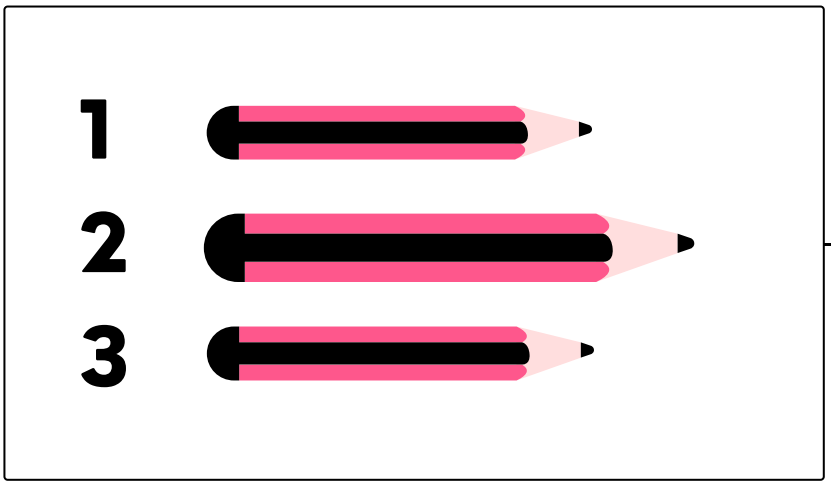

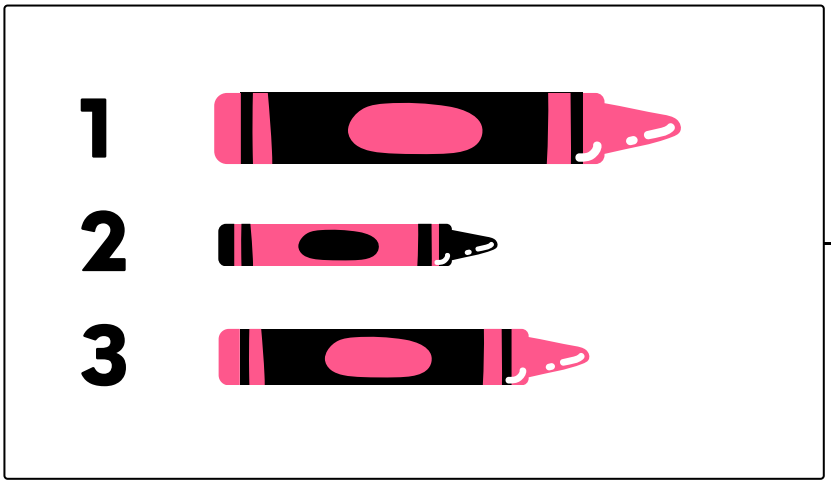

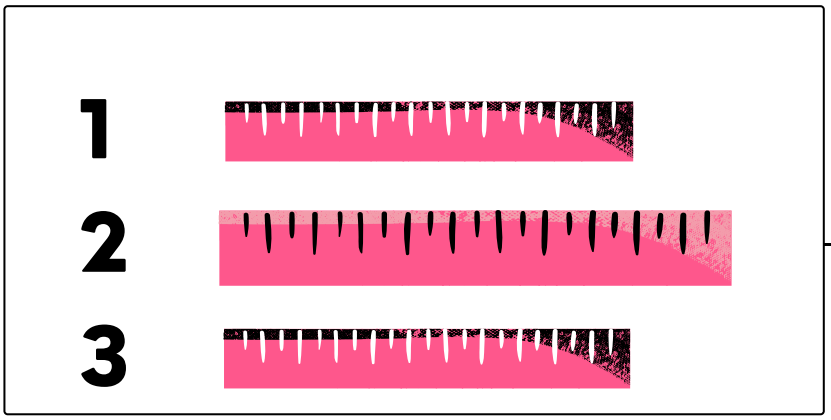

Which of the things below are the longest in each group?

Write down the number of the longest item in each set in the box on the right.