Name :

Date :

Subtraction within 10

Solve the subtraction problems below. Write your answers in the space provided.

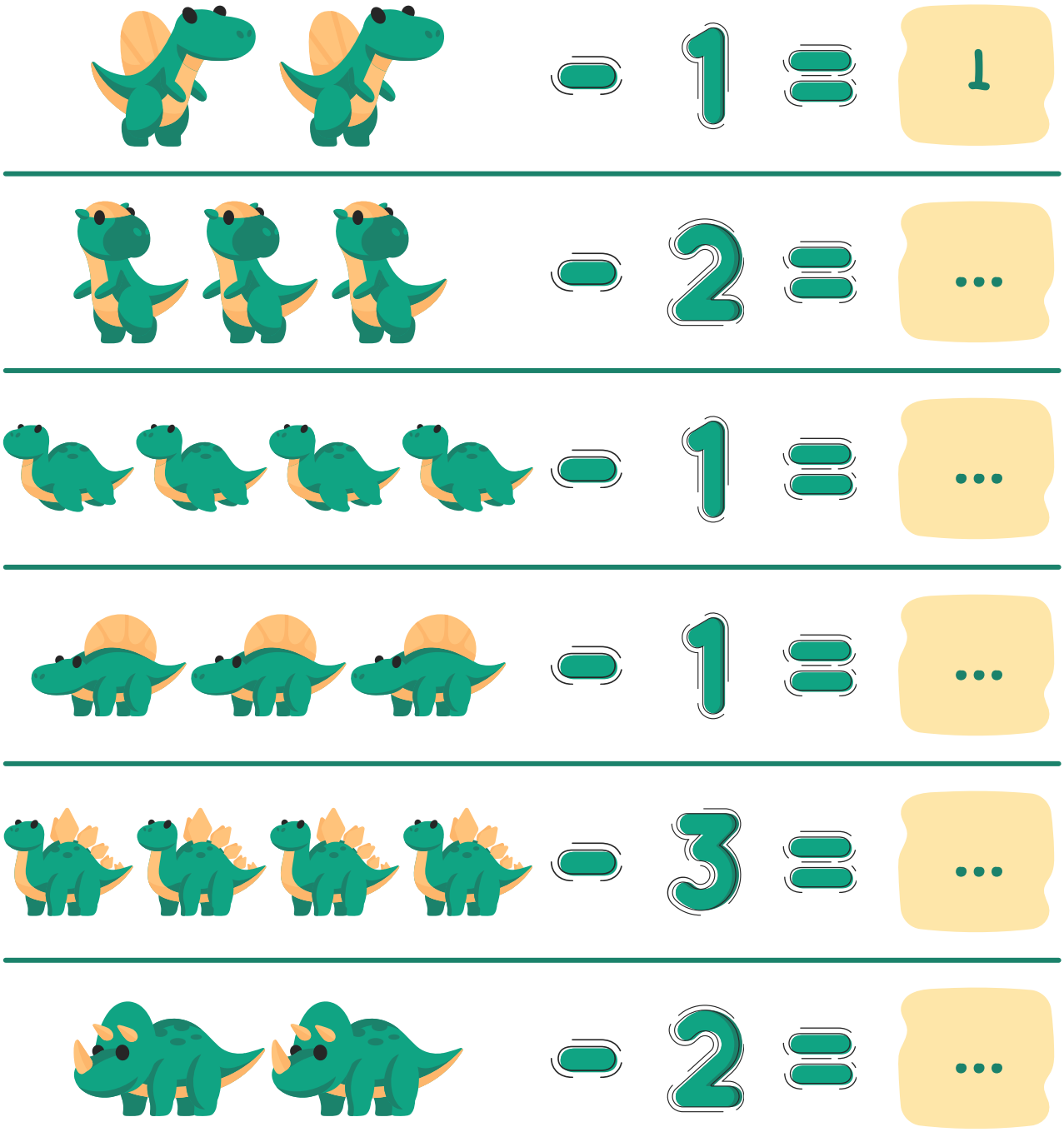