Name :

Date :

Telling Time

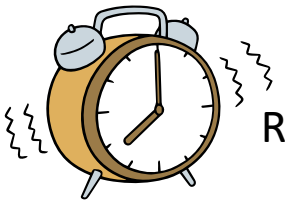

Read the Clockwise and Write the Time in the section below.

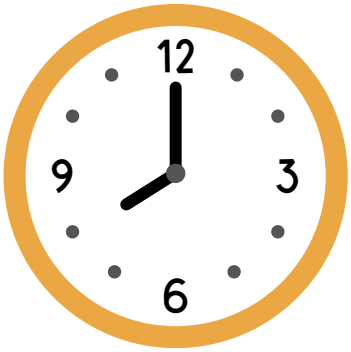

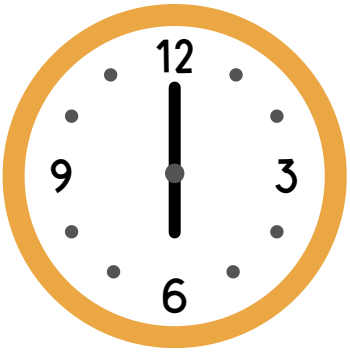

:

:

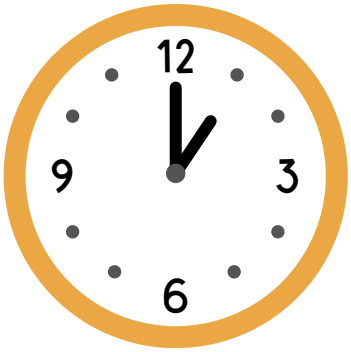

:

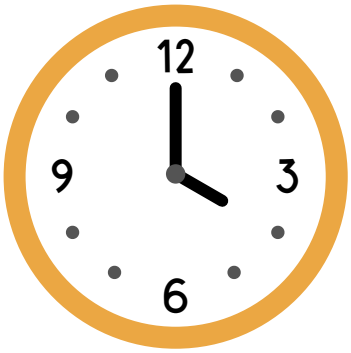

:

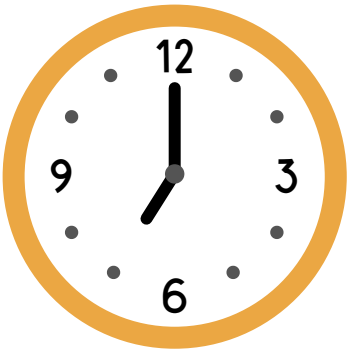

:

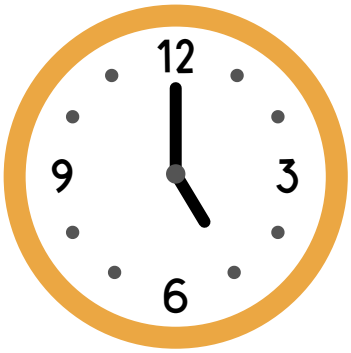

:

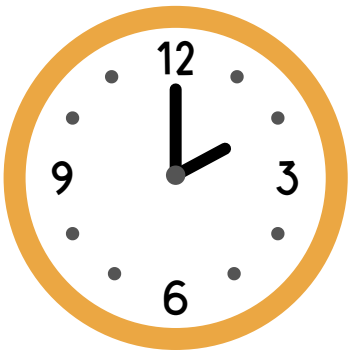

:

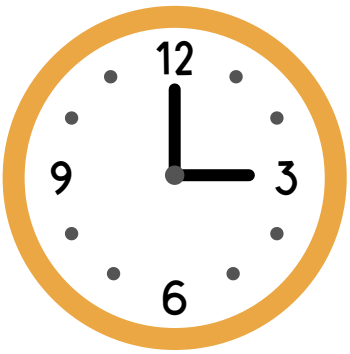

:

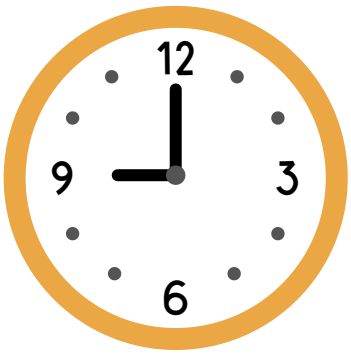

: